# Year 2
# Statistics

Name _____

**1** Rosie draws a tally chart for the hair colour of the children in her class.

| Hair colour | Tally | Number |
|---|---|---|
| Brown | 𝍸 𝍸 III | |
| Blonde | | II |
| Black | 𝍸 I | 6 |
| Ginger | II | 2 |

How many children have brown hair?

_____ children

1 mark

Complete the tally for children with blonde hair.

1 mark

How many children are in Rosie's class?

_____ children

1 mark

**2**

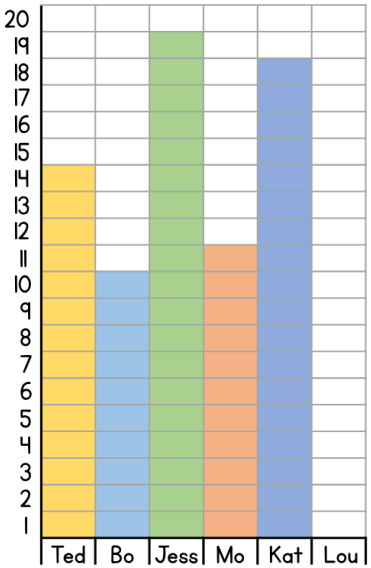

The children in class 2 have a competition.
They count how many balls go through a hoop in 1 minute.
The diagram shows the results.

Who gets the most balls through the hoop?

_____

1 mark

How many more balls does Kat get through the hoop than Mo?

_____

1 mark

Lou gets 5 balls through the hoop.
Show this information on the block diagram.

1 mark

**3** The pictogram shows how much money 4 children have in their money box.

| Child | Money |
|---|---|
| Teddy | ○ ○ ○ ○ ○ |
| Jack | ○ ○ ○ ○ |
| Eva | ○ ○ |
| Dora | ○ ○ ○ ○ ○ ○ ○ |

Each ○ represents £5

How much money does Jack have?

£ _____ [ ] 1 mark

How much more money does Dora have than Eva?

£ _____ [ ] 1 mark

If Teddy spends £5, how much money does he have left?

£ _____ [ ] 1 mark

**4** The pictogram shows how many eggs some chickens lay each day.

| Day | Number of eggs |
|---|---|
| Monday | 🥚 🥚 🥚 |
| Tuesday | 🥚 🥚 🥚 🥚 |
| Wednesday | 🥚 🥚 |
| Thursday | |
| Friday | |

Each 🥚 represents 2 eggs.

How many eggs were laid on Wednesday?

_____ eggs [ ] 1 mark

On Thursday, the chickens lay 4 eggs.
On Friday, the chickens lay one more egg than they do on Thursday.
Complete the pictogram. [ ] 2 marks

Circle how confident you feel with statistics.

1 2 3 4 5

Not confident — Very confident